Year 1 Homework 17/11/17

In Maths this week we have been learning about 3D shapes. Please have a look around your house for any 3D shapes you might be able to find. Here are some that we have looked at. Please cut out the 3D shape and stick it next to the correct photo.

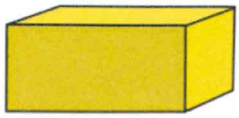 cuboid	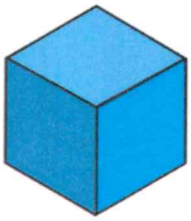 cube	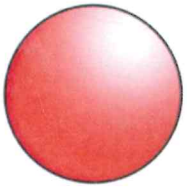 sphere
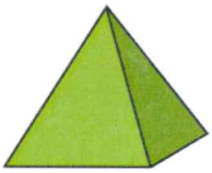 pyramid	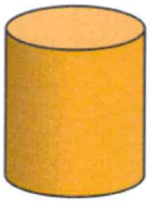 cylinder	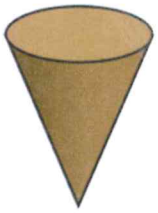 cone

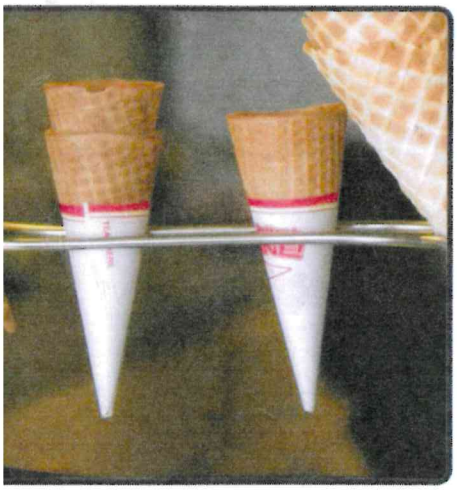

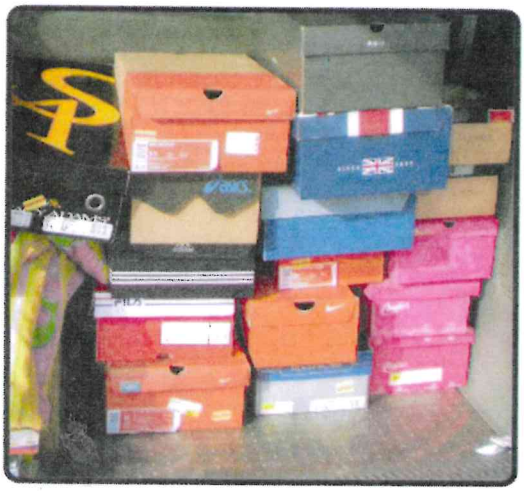

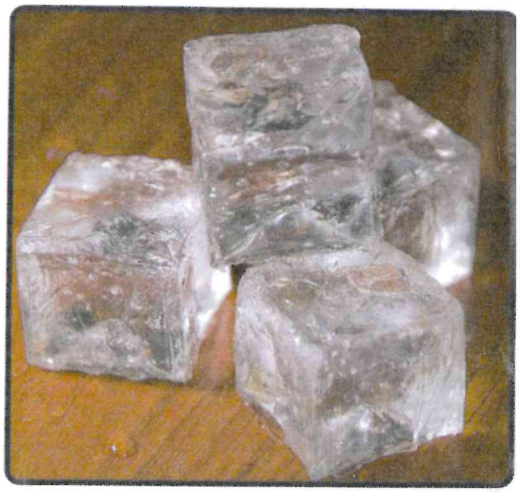

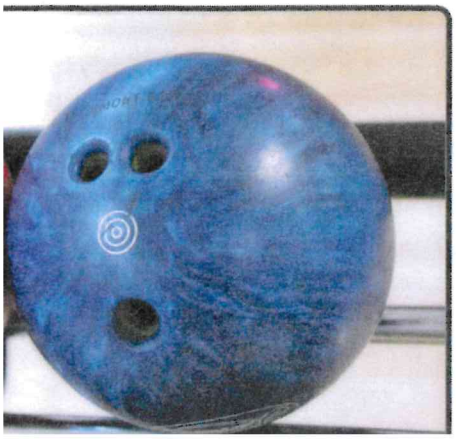

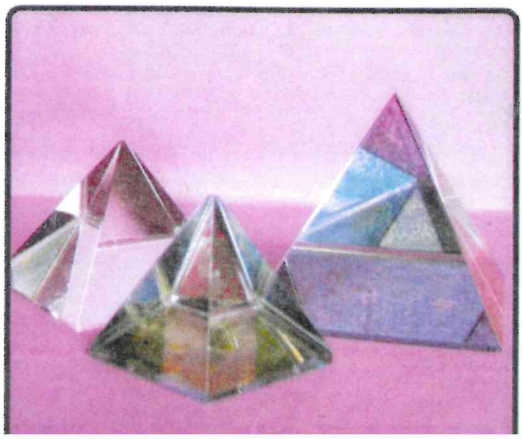

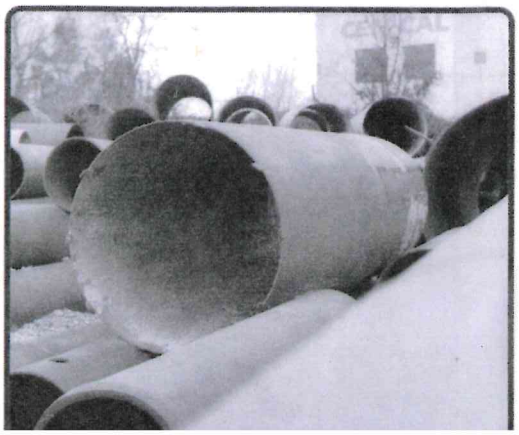